Telling Time
Worksheets
For grade 3

Name: _____

https://whatistheurl.com

Telling Time Worksheet

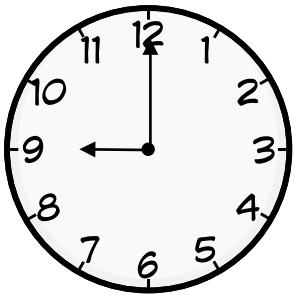

Q) Read the time under the clock and draw the hands in the clock.

9:00

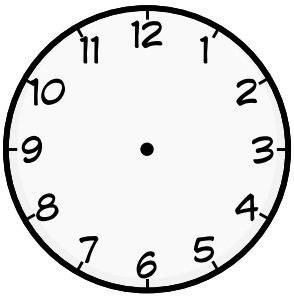

4:00

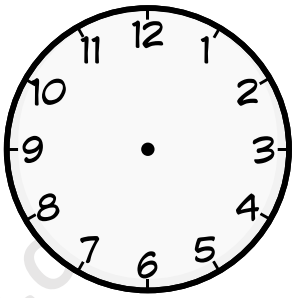

1:30

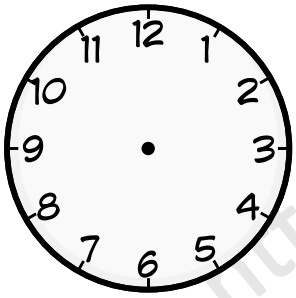

1:05

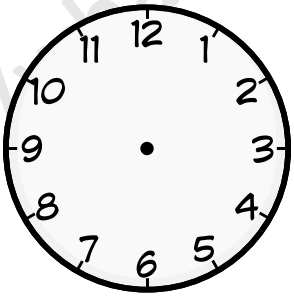

2:30

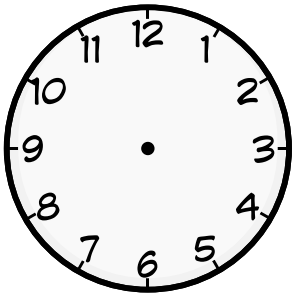

3:00

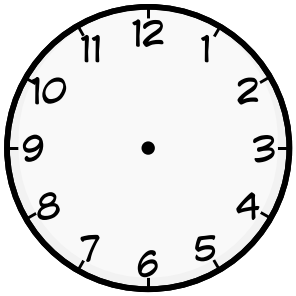

5:50

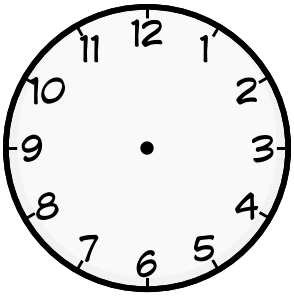

2:10

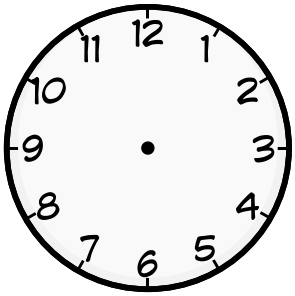

4:15

https://whatistheurl.com

Please visit our site for worksheets and charts https://whatistheurl.com/

Name: _____

https://whatistheurl.com

Telling Time Worksheet

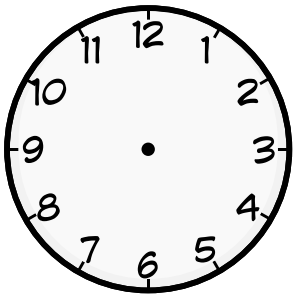

Q) Read the time under the clock and draw the hands in the clock.

4:05

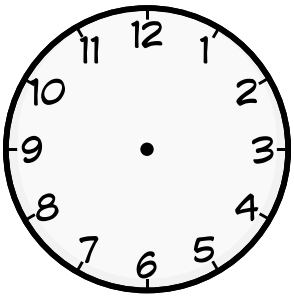

6:00

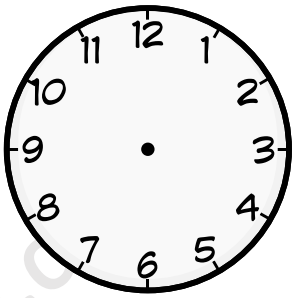

9:10

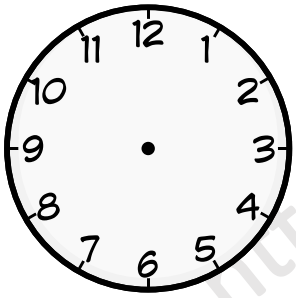

11:45

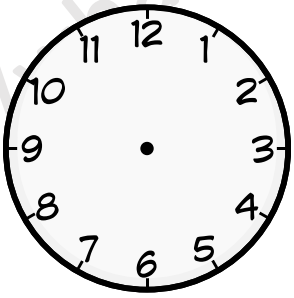

1:25

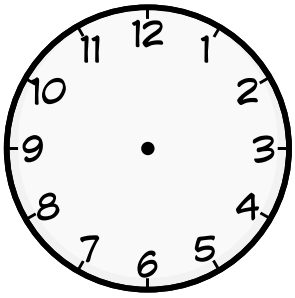

4:35

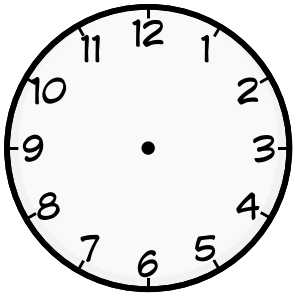

6:20

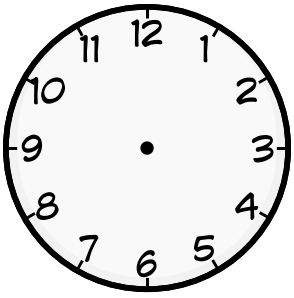

10:30

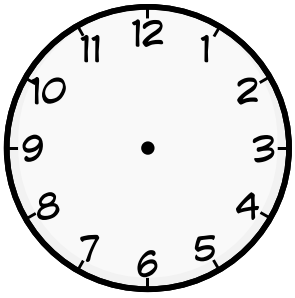

7:05

https://whatistheurl.com

Please visit our site for worksheets and charts https://whatistheurl.com/

Name: _____

https://whatistheurl.com

Telling Time Worksheet

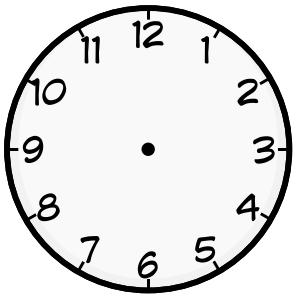

Q) Read the time under the clock and draw the hands in the clock.

3:00

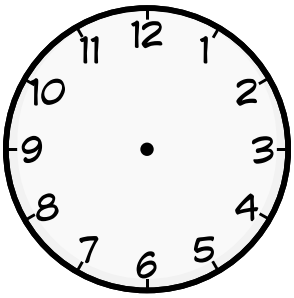

10:20

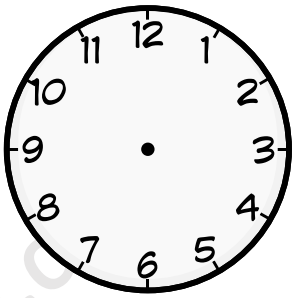

12:00

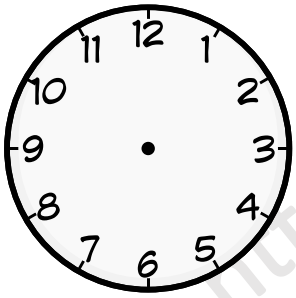

2:05

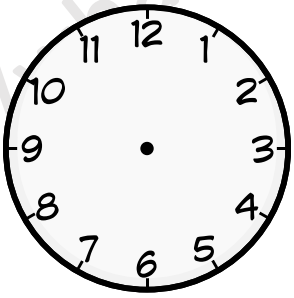

2:40

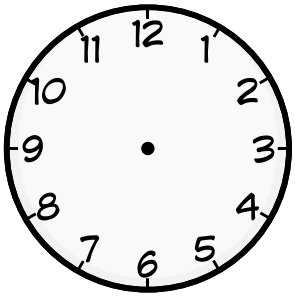

6:20

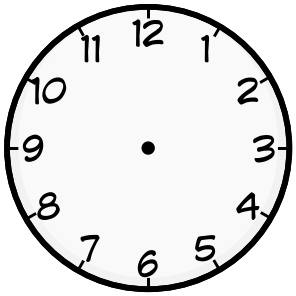

6:20

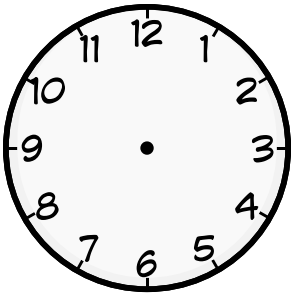

3:10

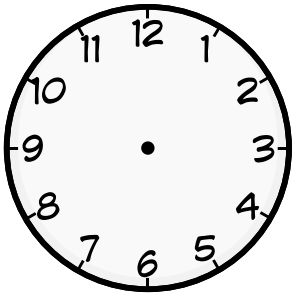

7:30

https://whatistheurl.com

Please visit our site for worksheets and charts https://whatistheurl.com/

Name: _____

https://whatistheurl.com

Telling Time Worksheet

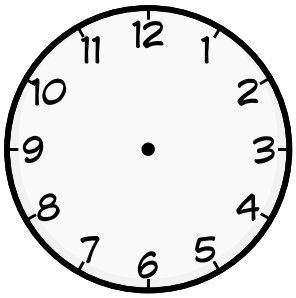

Q) Read the time under the clock and draw the hands in the clock.

3:45

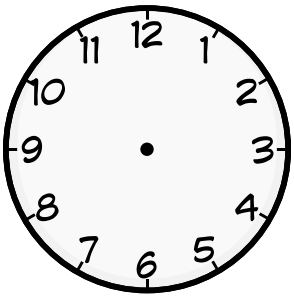

9:25

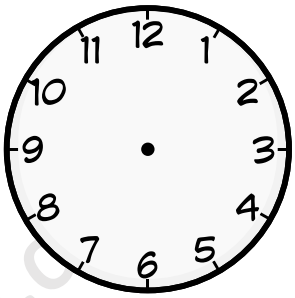

8:35

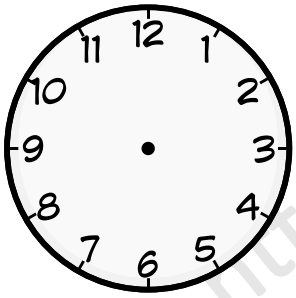

2:15

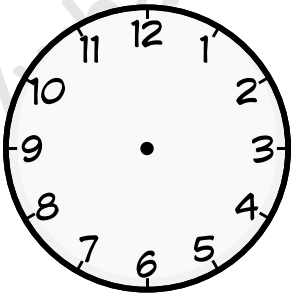

8:10

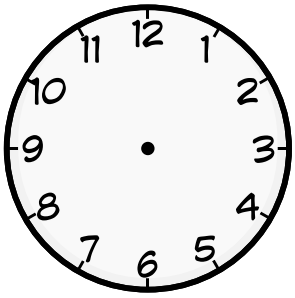

8:30

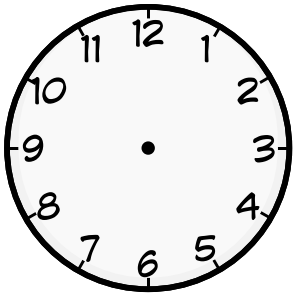

9:40

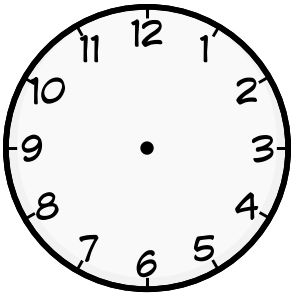

11:35

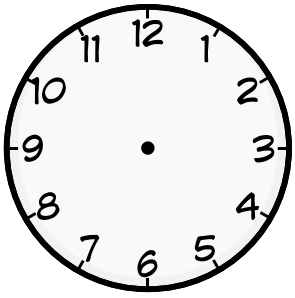

5:15

https://whatistheurl.com

Please visit our site for worksheets and charts https://whatistheurl.com/

Name: _____

https://whatistheurl.com

Telling Time Worksheet

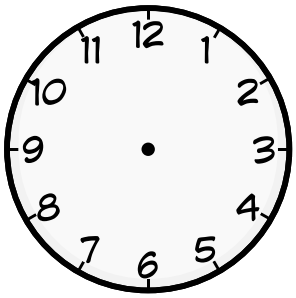

Q) Read the time under the clock and draw the hands in the clock.

5:00

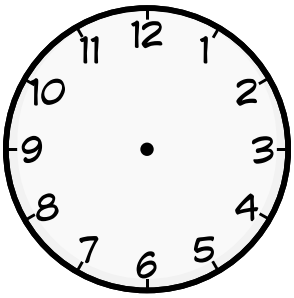

4:10

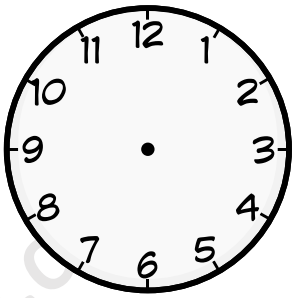

5:30

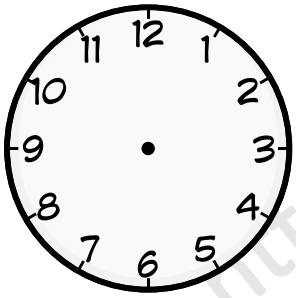

6:15

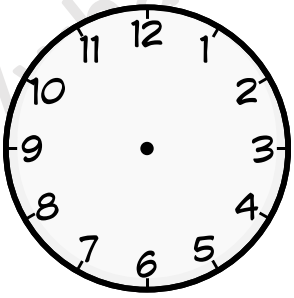

7:50

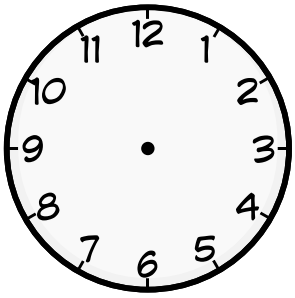

1:30

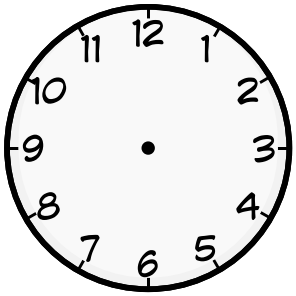

10:20

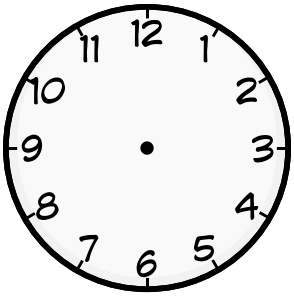

1:35

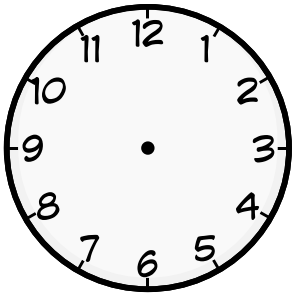

2:15

https://whatistheurl.com

Please visit our site for worksheets and charts https://whatistheurl.com/