Math Dice
Worksheets

https://whatistheurl.com

Dice Worksheet

Q.Count the numbers in the each die. Find the sum.

1. 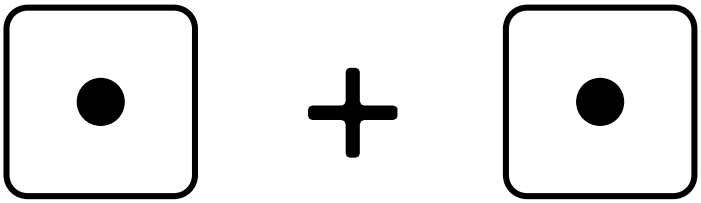 = ____

2. 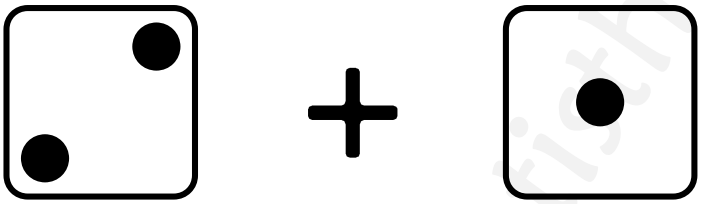 = ____

3. 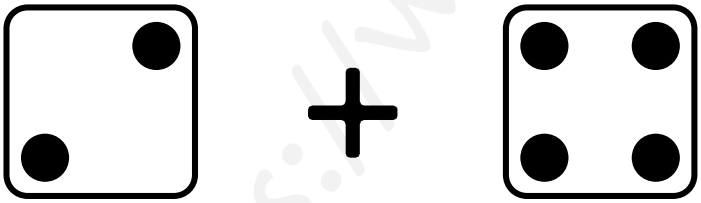 = ____

4. 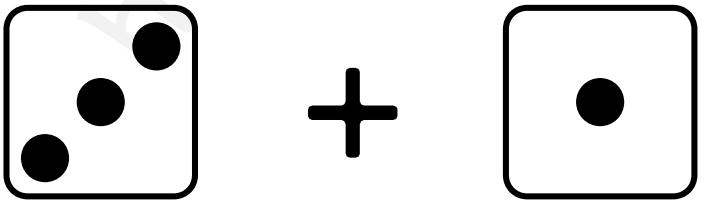 = ____

https://whatistheurl.com

Please visit our site for worksheets and charts https://whatistheurl.com/

https://whatistheurl.com

Dice Worksheet

Q.Count the numbers in the each die. Find the sum.

5. 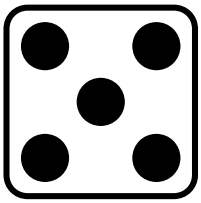 + 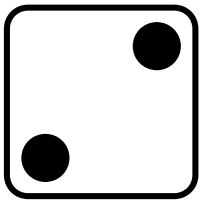 = ____

6. 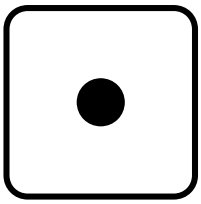 + 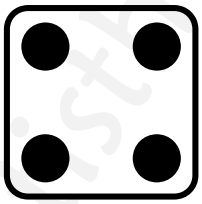 = ____

7. 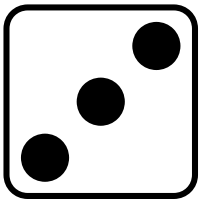 + 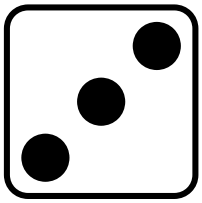 = ____

8. 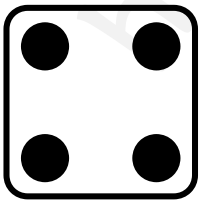 + 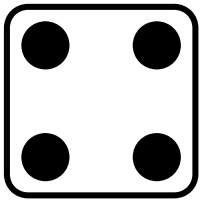 = ____

https://whatistheurl.com

Please visit our site for worksheets and charts https://whatistheurl.com/

https://whatistheurl.com

Dice Worksheet

Q.Count the numbers in the each die. Find the sum.

9. 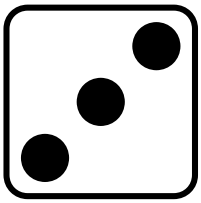 + 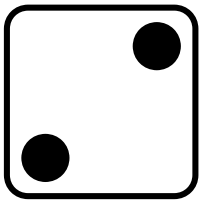 = ____

10. 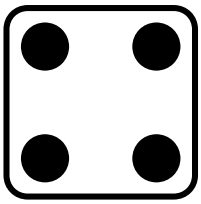 + 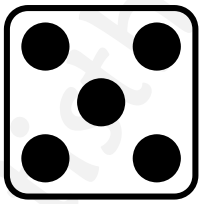 = ____

11. 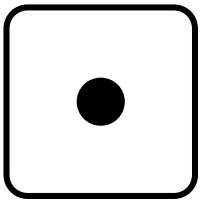 + 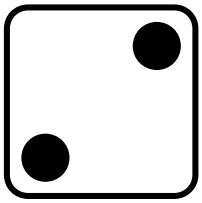 = ____

12. 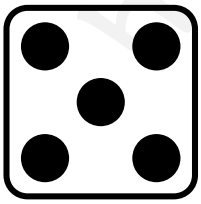 + 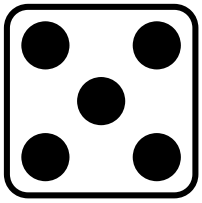 = ____

https://whatistheurl.com

Please visit our site for worksheets and charts https://whatistheurl.com/

https://whatistheurl.com

Dice Worksheet

Q.Count the numbers in the each die. Find the sum.

13. 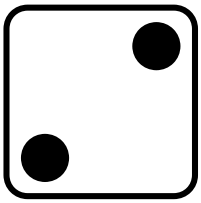 + 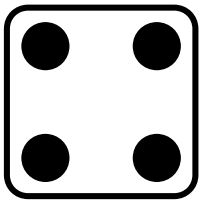 = ____

14. 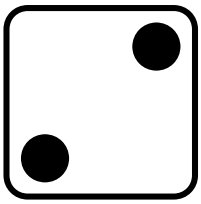 + 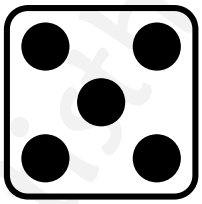 = ____

15. 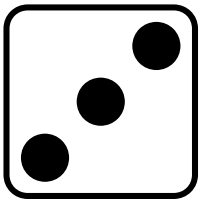 + 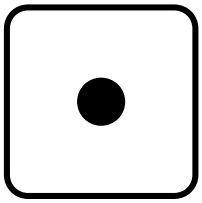 = ____

16. 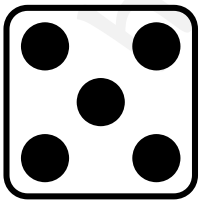 + 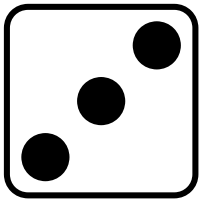 = ____

https://whatistheurl.com

Please visit our site for worksheets and charts https://whatistheurl.com/

https://whatistheurl.com

Dice Worksheet

Q.Count the numbers in the each die. Find the sum.

17. 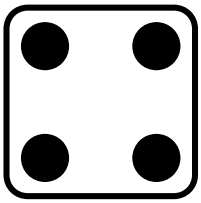 + 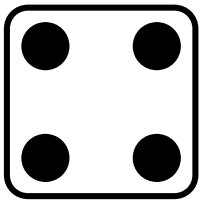 = ____

18. 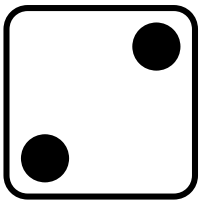 + 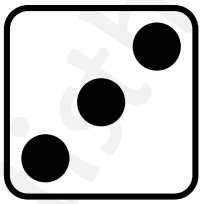 = ____

19. 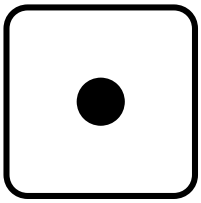 + 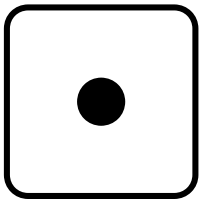 = ____

20. 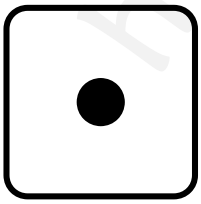 + 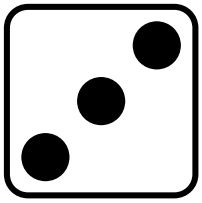 = ____

https://whatistheurl.com

Please visit our site for worksheets and charts https://whatistheurl.com/

https://whatistheurl.com

Dice Worksheet

Key

1) 2
2) 3
3) 5
4) 4
5) 7
6) 5
7) 6
8) 8
9) 5
10) 9
11) 2
12) 10
13) 6
14) 7
15) 4
16) 8
17) 8
18) 5
19) 2
20) 4

https://whatistheurl.com

Please visit our site for worksheets and charts https://whatistheurl.com/