Math Dice
Worksheets

https://whatistheurl.com

Dice Worksheet

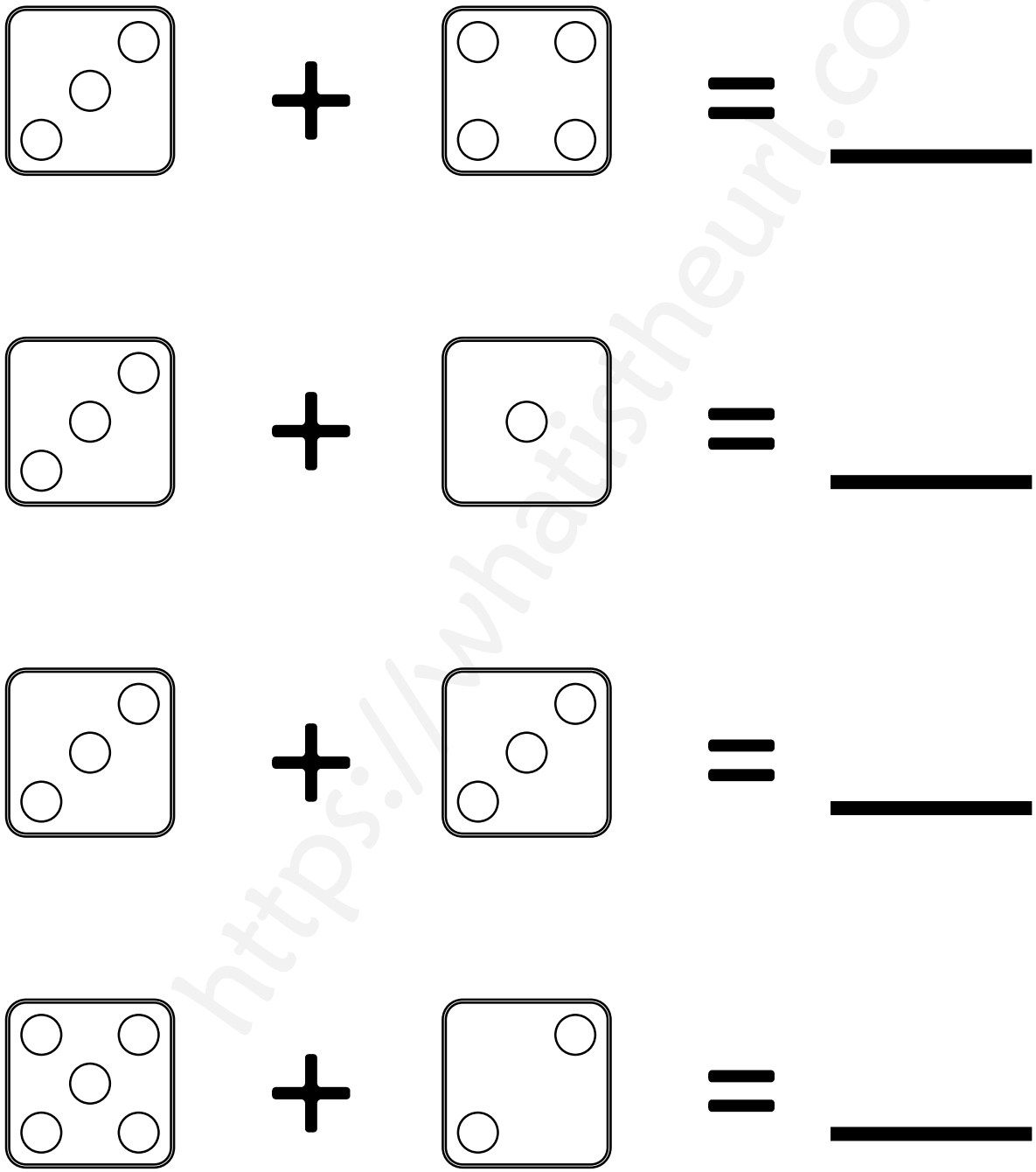

Count the numbers in the each die. Find the sum.

https://whatistheurl.com

Please visit our site for worksheets and charts https://whatistheurl.com/

https://whatistheurl.com

Dice Worksheet

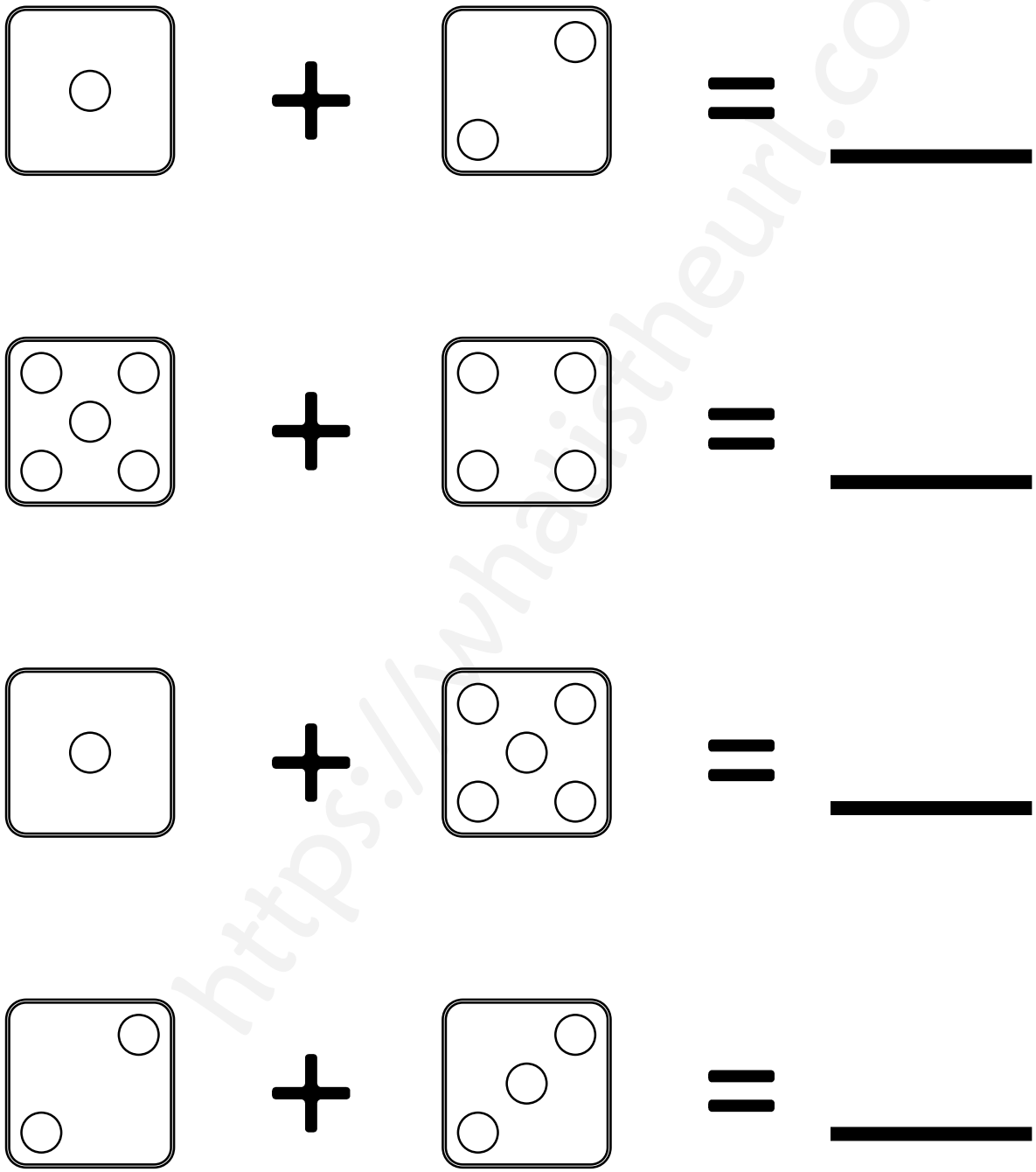

Count the numbers in the each die. Find the sum.

https://whatistheurl.com

Please visit our site for worksheets and charts https://whatistheurl.com/

https://whatistheurl.com

Dice Worksheet

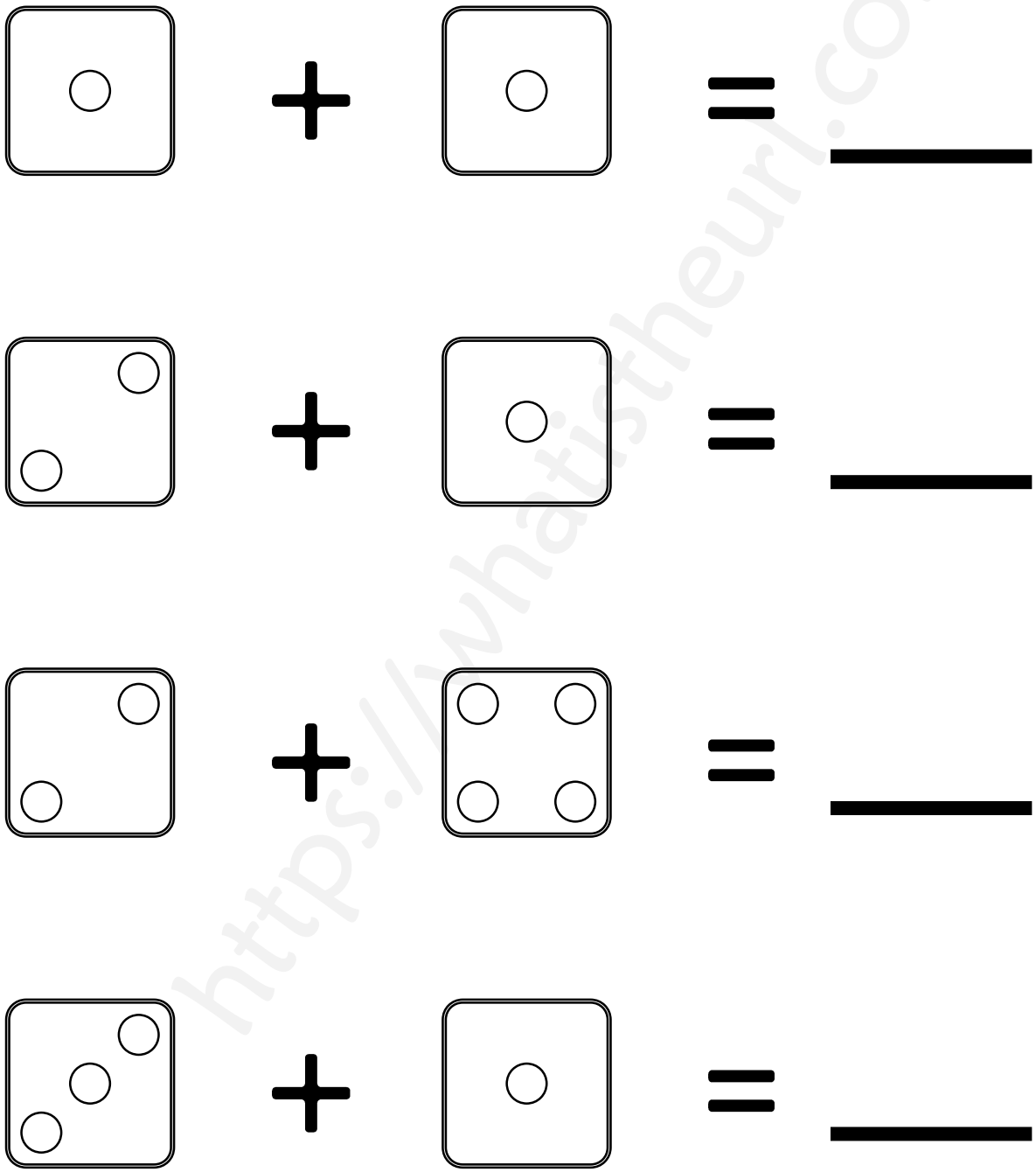

Count the numbers in the each die. Find the sum.

https://whatistheurl.com

Please visit our site for worksheets and charts https://whatistheurl.com/

https://whatistheurl.com

Dice Worksheet

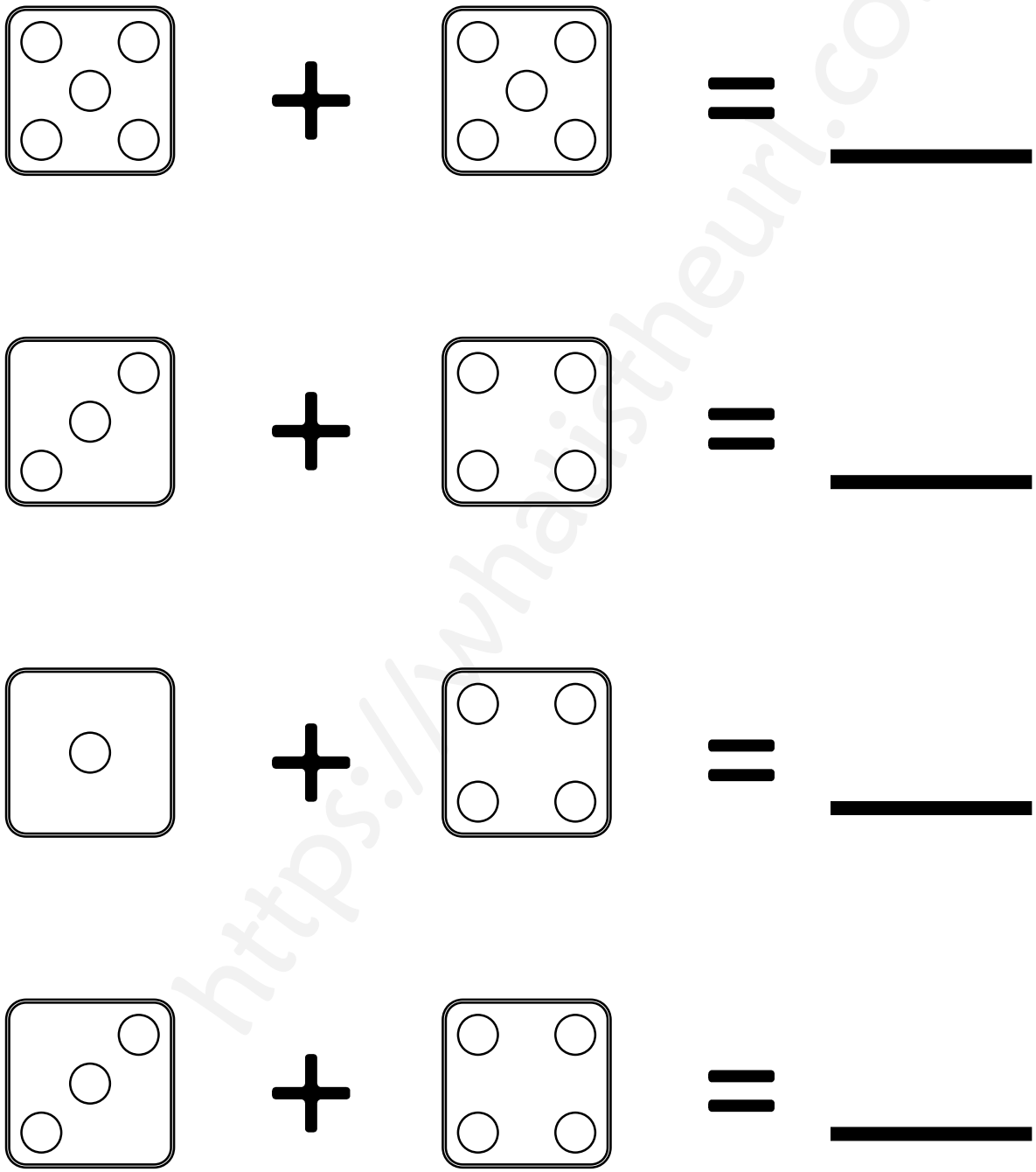

Count the numbers in the each die. Find the sum.

https://whatistheurl.com

Please visit our site for worksheets and charts https://whatistheurl.com/

https://whatistheurl.com

Dice Worksheet

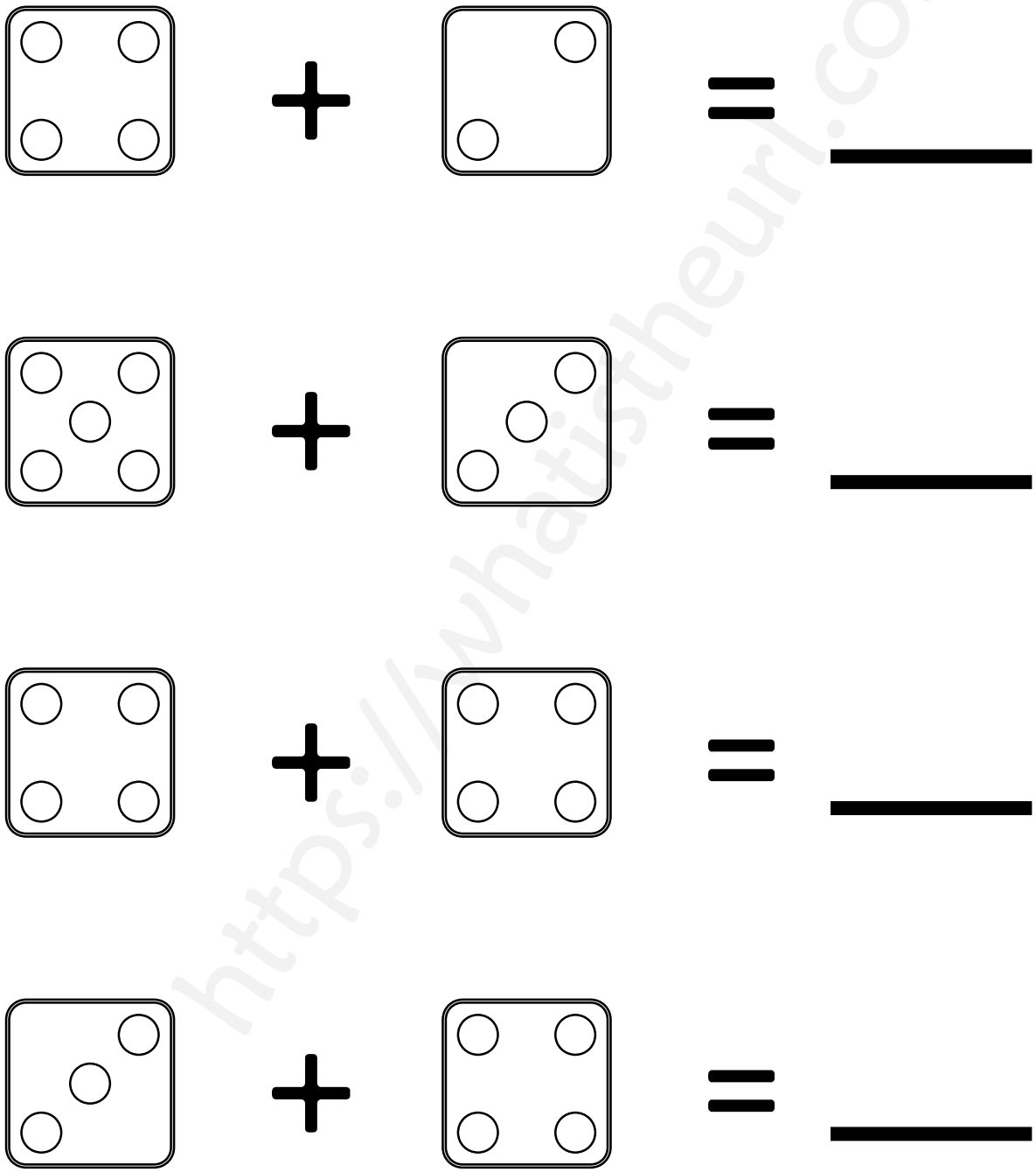

Count the numbers in the each die. Find the sum.

https://whatistheurl.com

Please visit our site for worksheets and charts https://whatistheurl.com/