Counting Numbers Worksheets for Grade 1

https://whatistheurl.com

Name : _____

Frame Counting

1.

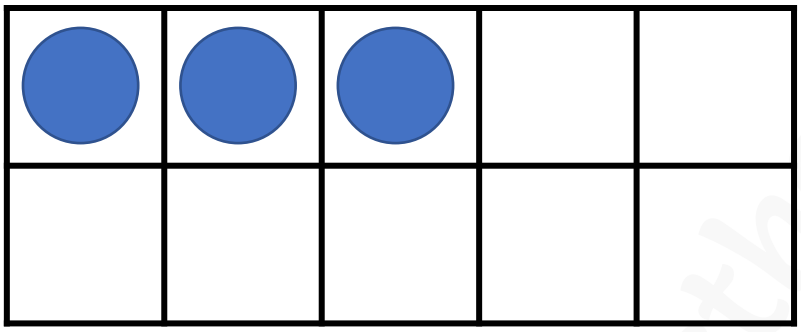

Count the circles in the frame. Draw a circle around the correct number.

1 2 3

2.

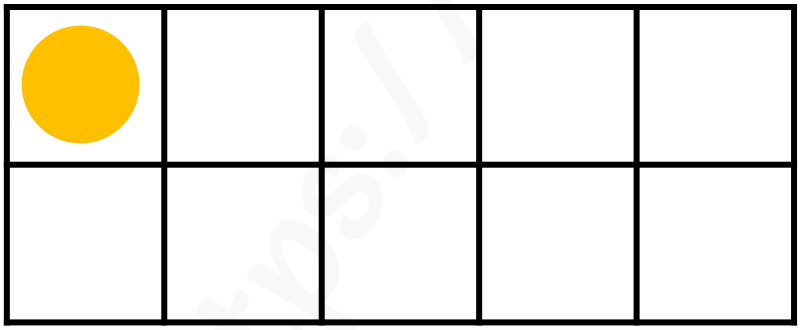

Count the circles in the frame. Draw a circle around the correct number.

1 2 3

https://whatistheurl.com

Please visit our site for worksheets and charts https://whatistheurl.com/

https://whatistheurl.com

Name : _____

Frame Counting

3.

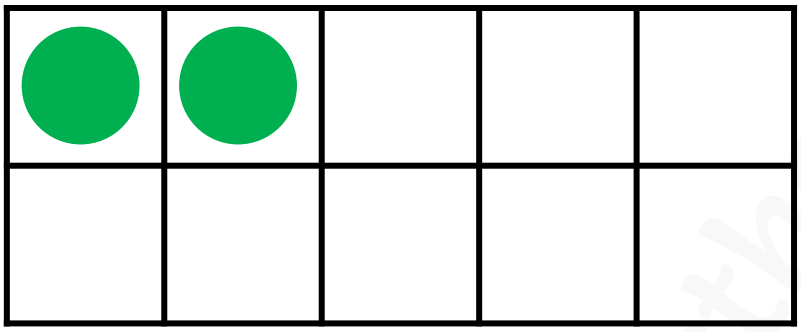

Count the circles in the frame. Draw a circle around the correct number.

4 2 3

4.

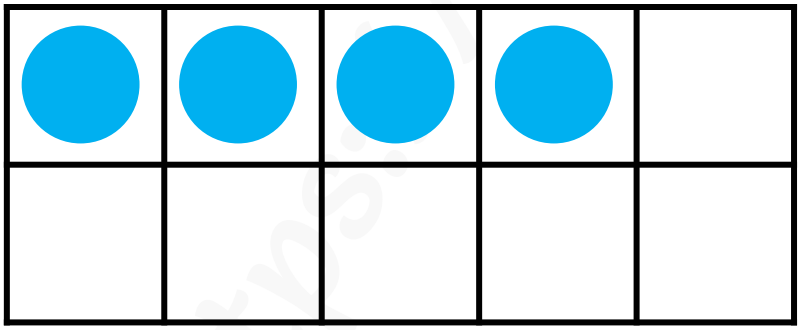

Count the circles in the frame. Draw a circle around the correct number.

1 4 3

https://whatistheurl.com

Please visit our site for worksheets and charts https://whatistheurl.com/

https://whatistheurl.com

Name : _____

Frame Counting

5.

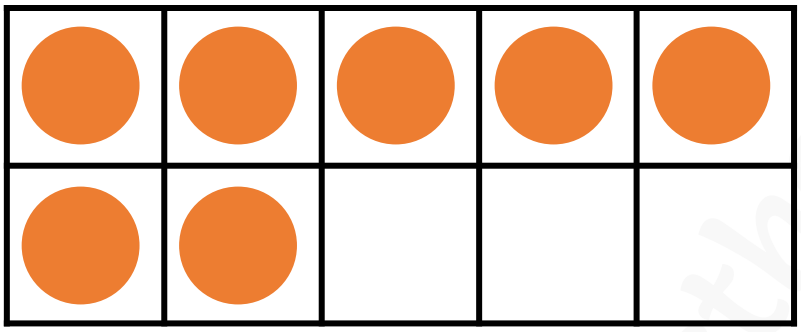

Count the circles in the frame. Draw a circle around the correct number.

9 5 7

6.

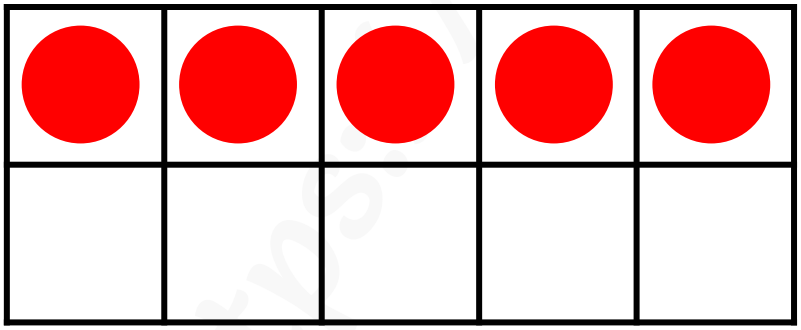

Count the circles in the frame. Draw a circle around the correct number.

6 5 8

https://whatistheurl.com

Please visit our site for worksheets and charts https://whatistheurl.com/

https://whatistheurl.com

Name : _____

Frame Counting

7.

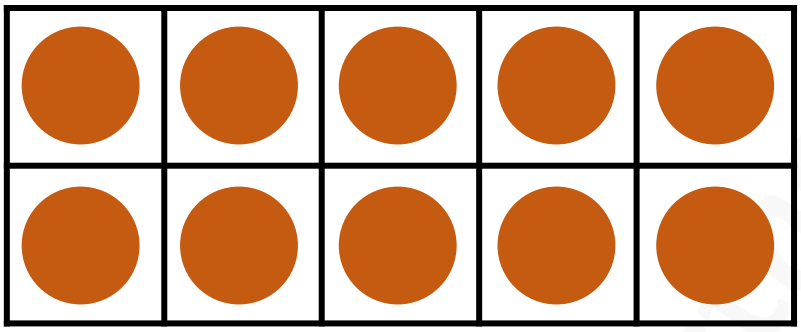

Count the circles in the frame. Draw a circle around the correct number.

10 9 7

8.

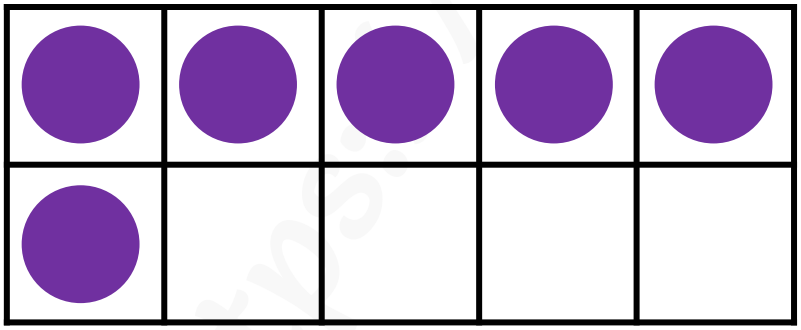

Count the circles in the frame. Draw a circle around the correct number.

5 4 6

https://whatistheurl.com

https://whatistheurl.com

Name : _____

Frame Counting

9.

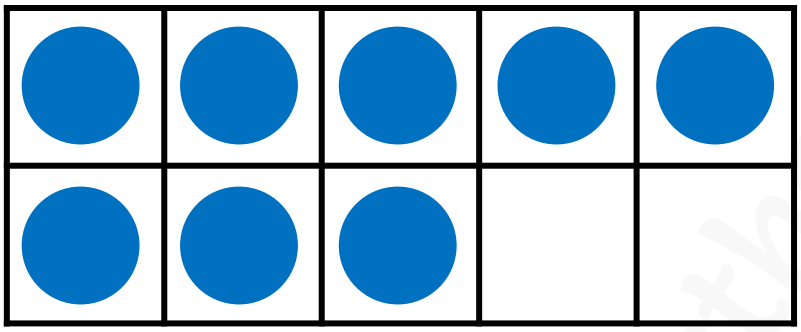

Count the circles in the frame. Draw a circle around the correct number.

7 8 6

10.

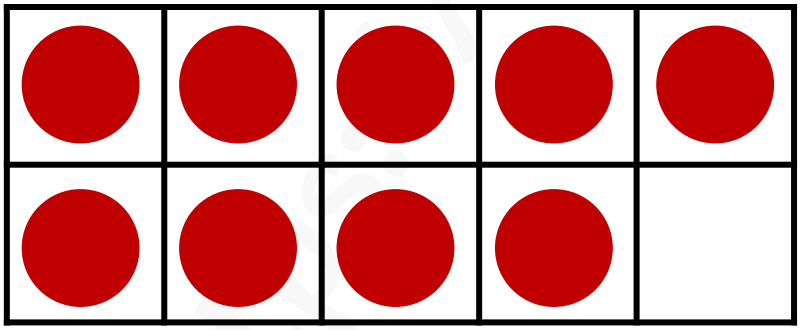

Count the circles in the frame. Draw a circle around the correct number.

9 8 7

https://whatistheurl.com

Please visit our site for worksheets and charts https://whatistheurl.com/