Name _____

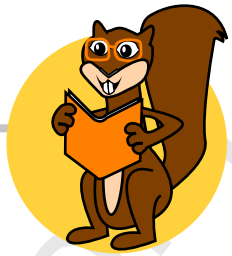

Addition

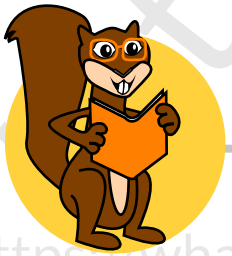

Add each number and write the answer

https://whatistheurl.com

10 + 3 =	17 + 8 =	16 + 1 =	19 + 15 =
14 + 18 =	11 + 16 =	15 + 3 =	16 + 18 =
13 + 9 =	17 + 9 =	19 + 15 =	12 + 17 =
14 + 8 =	15 + 10 =	18 + 6 =	10 + 5 =

https://whatistheurl.com

Name _____

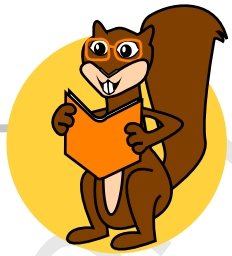

Addition

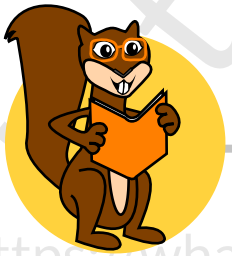

Add each number and write the answer

https://whatistheurl.com

19 + 12	19 + 13	17 + 8	15 + 5
12 + 14	17 + 1	11 + 9	10 + 20
16 + 11	11 + 10	14 + 18	13 + 7
14 + 6	18 + 5	20 + 19	18 + 13

https://whatistheurl.com

Name _____

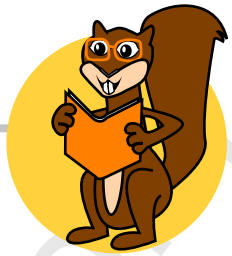

Addition

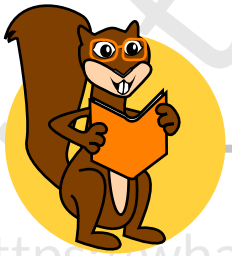

Add each number and write the answer

https://whatistheurl.com

15 + 18	10 + 17	12 + 6	17 + 7
13 + 16	20 + 19	18 + 12	11 + 2
17 + 3	16 + 3	17 + 11	16 + 1
16 + 14	11 + 13	13 + 11	20 + 5

https://whatistheurl.com

Name _____

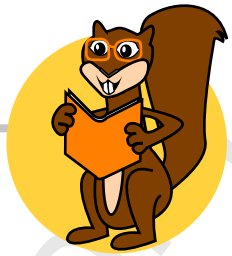

Addition

Add each number and write the answer

https://whatistheurl.com

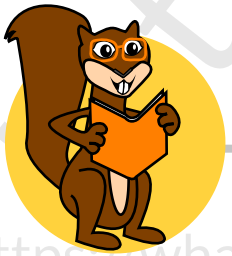

18 + 4	14 + 17	20 + 19	20 + 10
20 + 19	18 + 15	17 + 9	15 + 16
14 + 16	10 + 1	17 + 12	19 + 12
18 + 13	19 + 20	16 + 17	15 + 3

https://whatistheurl.com

Name _____

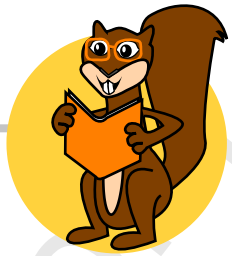

Addition

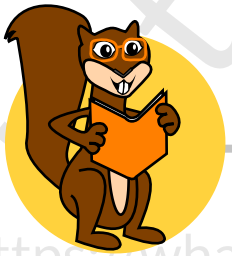

Add each number and write the answer

https://whatistheurl.com

15 + 16	13 + 15	12 + 3	15 + 9
16 + 4	13 + 11	16 + 19	11 + 3
16 + 6	19 + 1	20 + 7	10 + 15
17 + 18	20 + 18	18 + 20	20 + 5

https://whatistheurl.com

Name _____

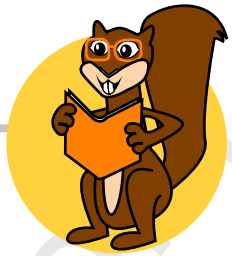

Addition

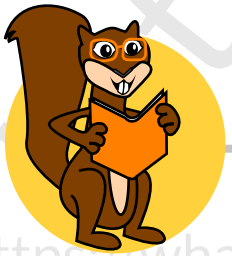

Add each number and write the answer

https://whatistheurl.com

14 + 3 =	20 + 11 =	13 + 5 =	16 + 16 =
17 + 17 =	11 + 4 =	18 + 9 =	14 + 12 =
17 + 7 =	10 + 2 =	12 + 20 =	12 + 1 =
20 + 1 =	20 + 2 =	15 + 8 =	16 + 6 =

https://whatistheurl.com