Elapsed Time

Write the correct time which has elapsed between the two clocks.

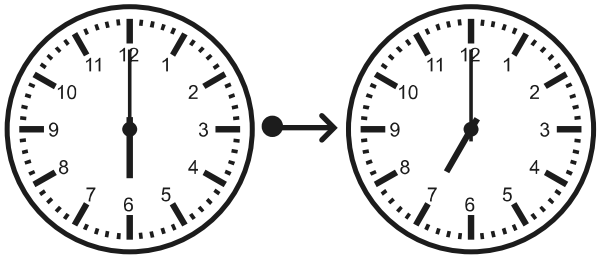

Elapsed time ____ hours

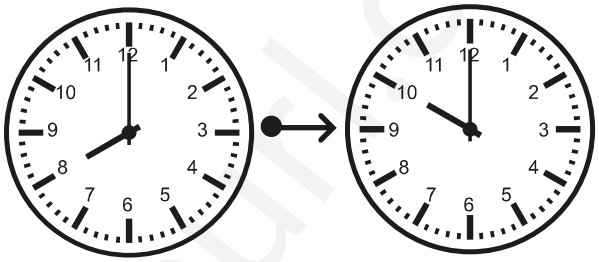

Elapsed time ____ hours

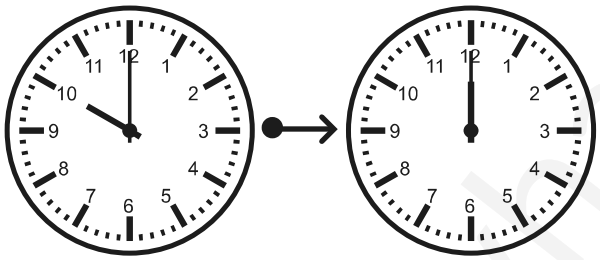

Elapsed time ____ hours

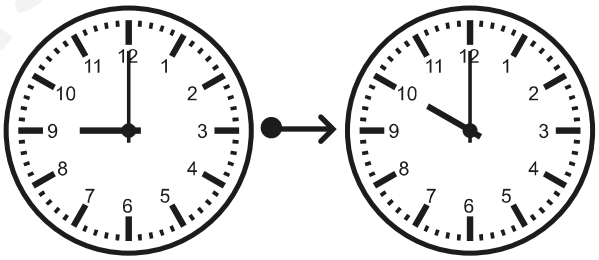

Elapsed time ____ hours

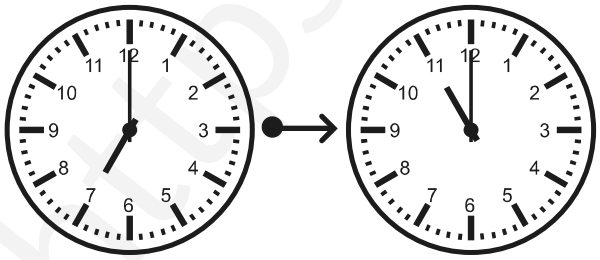

Elapsed time ____ hours

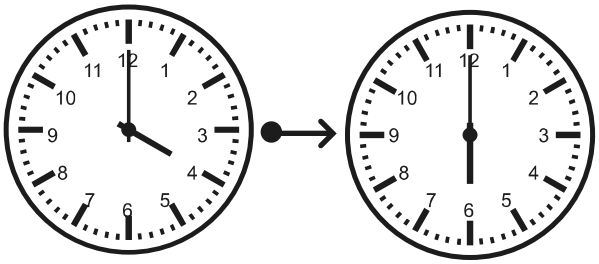

Elapsed time ____ hours

https://whatistheurl.com

Answer Key

Write the correct time which has elapsed between the two clocks.

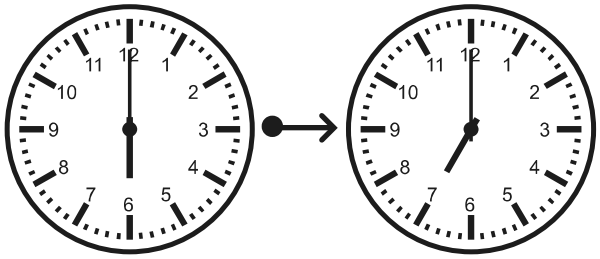

Elapsed time 1 hours

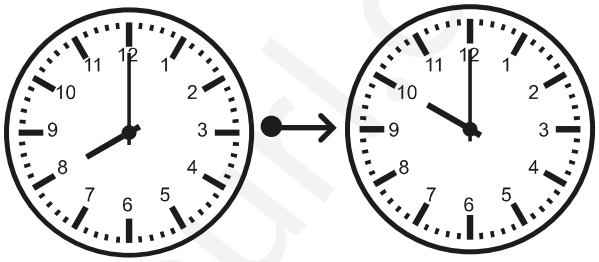

Elapsed time 2 hours

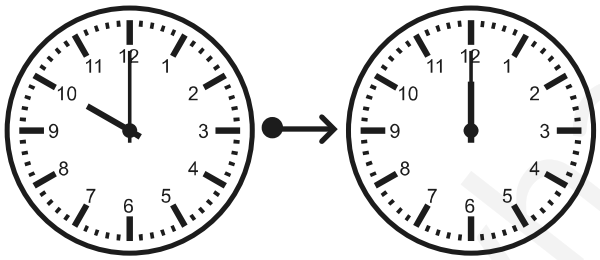

Elapsed time 2 hours

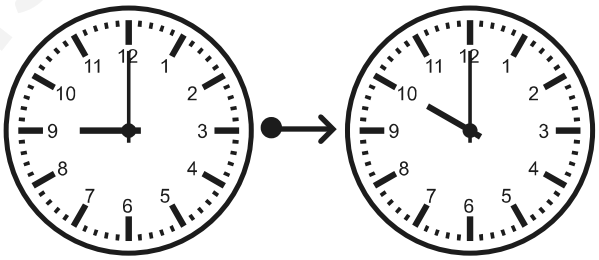

Elapsed time 1 hours

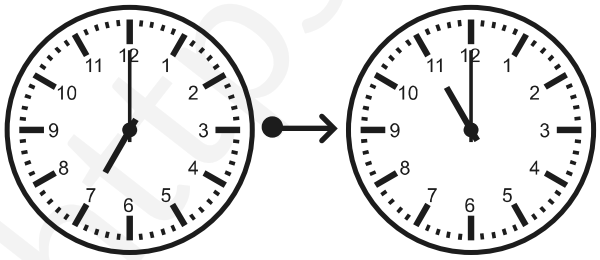

Elapsed time 4 hours

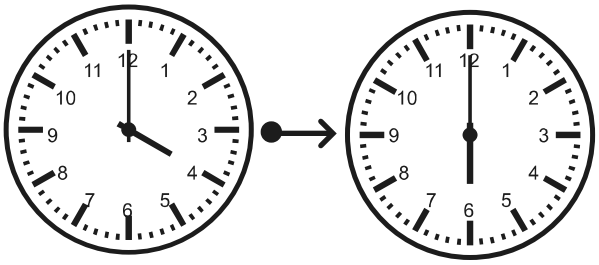

Elapsed time 2 hours

https://whatistheurl.com