Elapsed Time

Write the correct time which has elapsed between the two clocks.

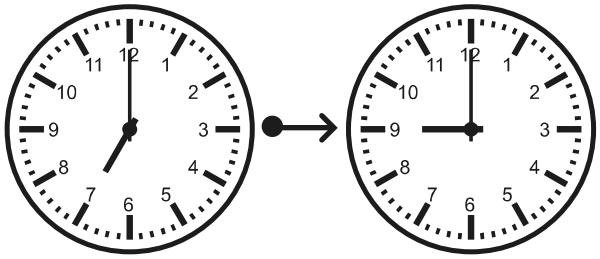

Elapsed time ☐ hours

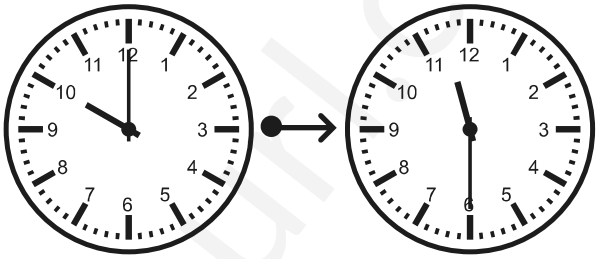

Elapsed time ☐ hours

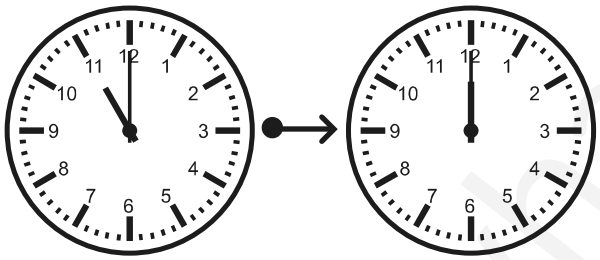

Elapsed time ☐ hours

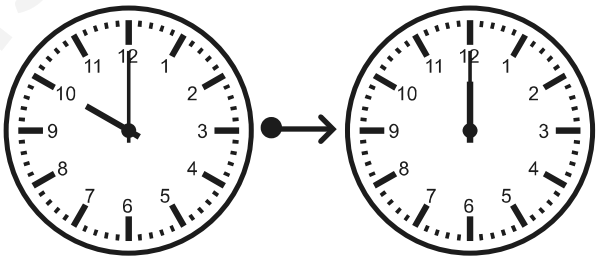

Elapsed time ☐ hours

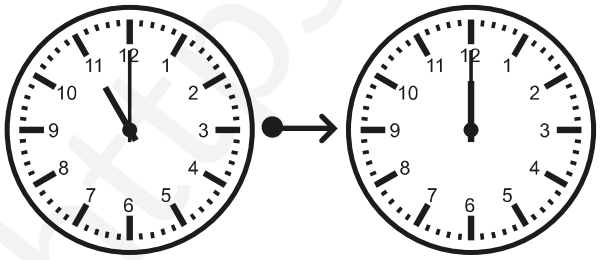

Elapsed time ☐ hours

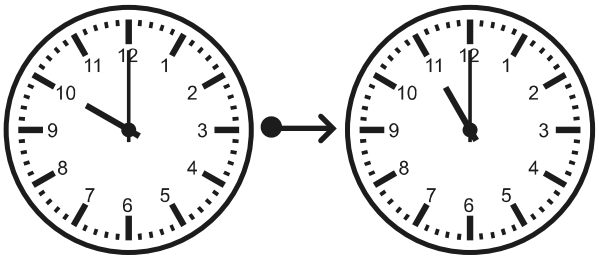

Elapsed time ☐ hours

https://whatistheurl.com

https://whatistheurl.com

Answer Key

Write the correct time which has elapsed between the two clocks.

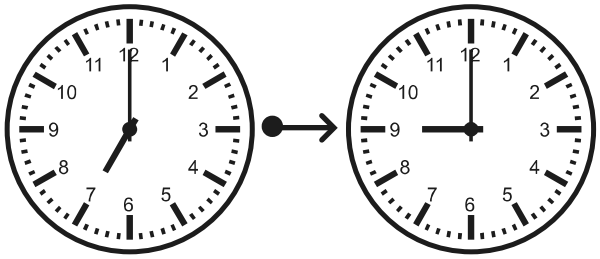

Elapsed time 2 hours

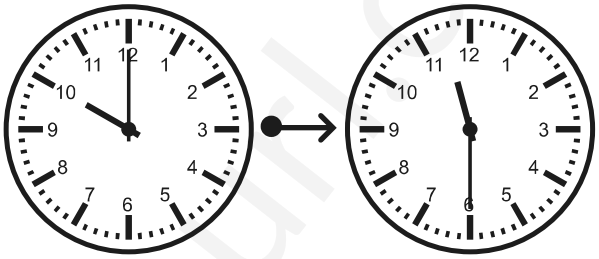

Elapsed time 1.5 hours

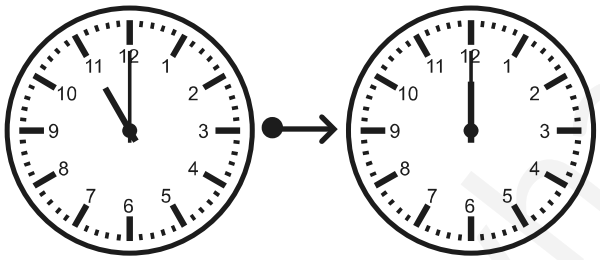

Elapsed time 1 hours

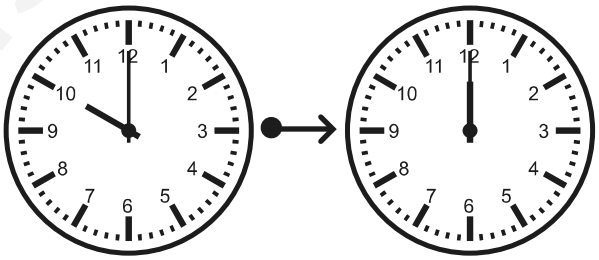

Elapsed time 2 hours

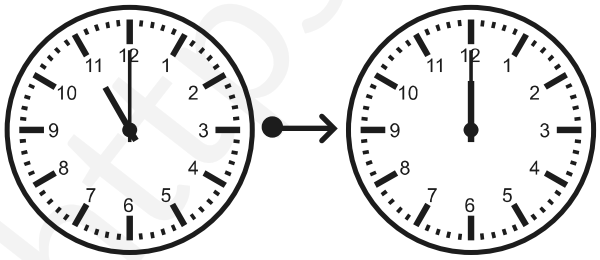

Elapsed time 1 hours

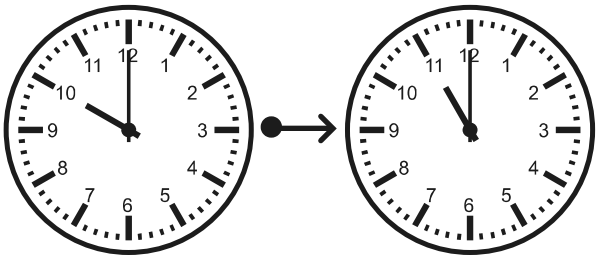

Elapsed time 1 hours

Please visit our site for worksheets and charts https://whatistheurl.com/