Name _____

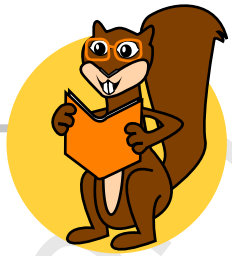

Addition

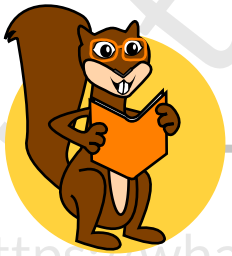

Add each number and write the answer

https://whatistheurl.com

16 + 20	15 + 11	18 + 20	17 + 9
15 + 1	14 + 16	13 + 5	19 + 19
17 + 13	12 + 10	15 + 11	11 + 8
19 + 18	13 + 9	10 + 4	12 + 12

https://whatistheurl.com

Name _____

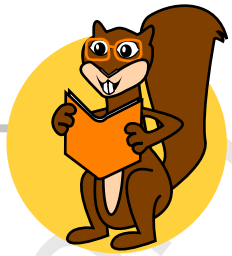

Addition

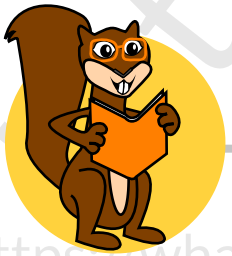

Add each number and write the answer

https://whatistheurl.com

20 + 15	20 + 20	13 + 6	17 + 20
15 + 10	12 + 4	11 + 17	11 + 13
15 + 3	15 + 12	18 + 4	19 + 19
11 + 9	20 + 13	12 + 10	10 + 18

https://whatistheurl.com

Name _____

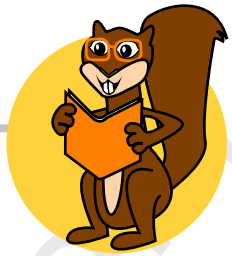

Addition

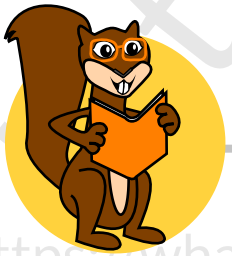

Add each number and write the answer

https://whatistheurl.com

17 + 12	14 + 14	18 + 5	15 + 2
13 + 10	16 + 3	12 + 16	13 + 19
20 + 19	15 + 8	10 + 2	19 + 15
14 + 7	12 + 14	13 + 7	14 + 3

https://whatistheurl.com

Name _____

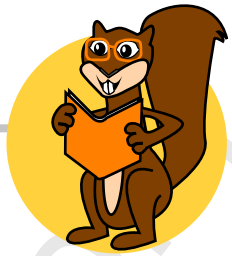

Addition

Add each number and write the answer

https://whatistheurl.com

18 + 7 =	12 + 6 =	10 + 17 =	16 + 5 =
13 + 15 =	11 + 13 =	12 + 10 =	18 + 3 =
15 + 5 =	10 + 11 =	20 + 9 =	14 + 20 =
19 + 2 =	18 + 4 =	16 + 11 =	19 + 7 =

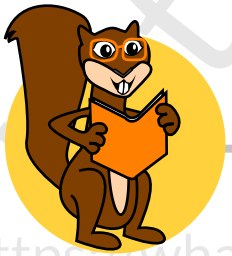

https://whatistheurl.com

Name _____

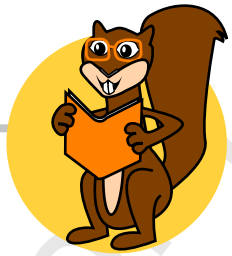

Addition

Add each number and write the answer

https://whatistheurl.com

13 + 17	18 + 10	20 + 9	17 + 5
16 + 7	15 + 20	10 + 8	19 + 9
17 + 2	14 + 13	10 + 15	13 + 1
19 + 14	18 + 8	20 + 18	14 + 1

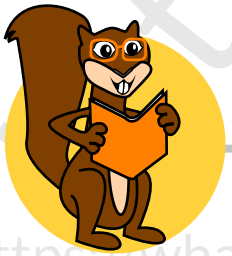

https://whatistheurl.com

Name _____

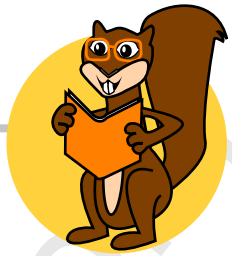

Addition

Add each number and write the answer

https://whatistheurl.com

12 + 14 =	18 + 8 =	14 + 7 =	19 + 10 =
17 + 13 =	19 + 15 =	13 + 2 =	11 + 16 =
20 + 14 =	14 + 8 =	15 + 1 =	12 + 9 =
19 + 4 =	14 + 19 =	17 + 19 =	15 + 13 =

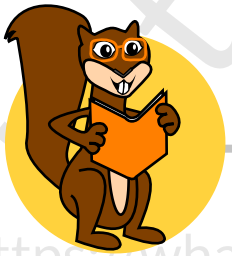

https://whatistheurl.com

Name _____

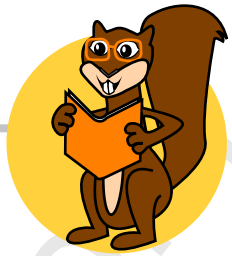

Addition

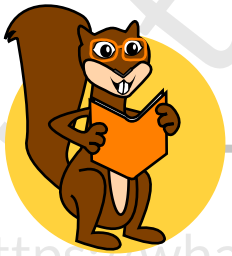

Add each number and write the answer

https://whatistheurl.com

18 + 20	14 + 19	15 + 12	16 + 6
17 + 11	15 + 15	17 + 10	10 + 8
12 + 18	15 + 3	13 + 16	14 + 9
18 + 11	16 + 16	12 + 2	11 + 5

https://whatistheurl.com

Name _____

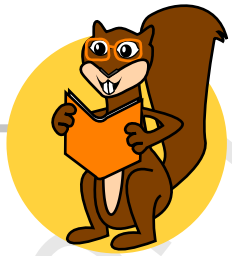

Addition

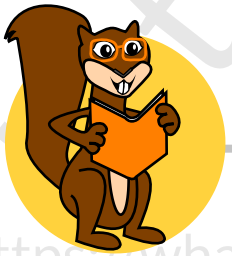

Add each number and write the answer

https://whatistheurl.com

10 + 2 =	10 + 1 =	15 + 13 =	12 + 16 =
12 + 17 =	15 + 9 =	11 + 3 =	19 + 5 =
16 + 6 =	14 + 9 =	17 + 11 =	16 + 14 =
18 + 13 =	19 + 10 =	11 + 1 =	17 + 3 =

https://whatistheurl.com

Name _____

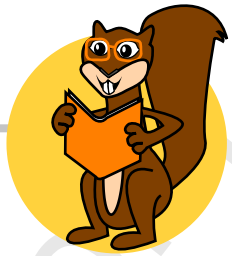

Addition

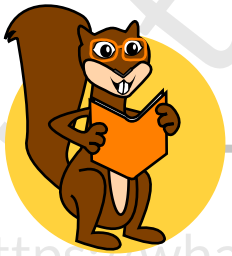

Add each number and write the answer

https://whatistheurl.com

10 + 16	13 + 10	15 + 15	11 + 10
16 + 20	16 + 18	16 + 2	17 + 14
11 + 3	12 + 13	20 + 5	19 + 15
17 + 11	18 + 20	14 + 13	10 + 7

https://whatistheurl.com

Name _____

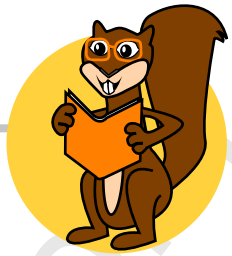

Addition

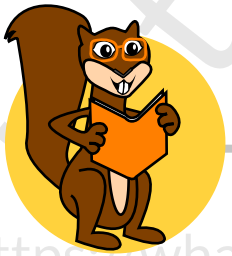

Add each number and write the answer

https://whatistheurl.com

11 + 13	18 + 13	12 + 8	13 + 19
16 + 12	14 + 1	16 + 4	17 + 9
10 + 12	18 + 11	14 + 6	19 + 20
16 + 15	15 + 1	11 + 7	14 + 16

https://whatistheurl.com

Name _____

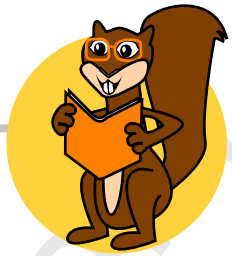

Addition

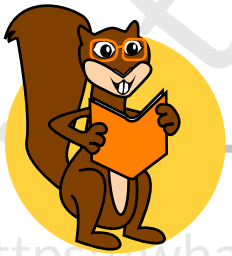

Add each number and write the answer

https://whatistheurl.com

15 + 14 =	17 + 6 =	17 + 13 =	14 + 2 =
19 + 20 =	10 + 13 =	16 + 2 =	20 + 16 =
20 + 4 =	12 + 19 =	16 + 7 =	13 + 10 =
15 + 3 =	20 + 15 =	11 + 11 =	11 + 5 =

https://whatistheurl.com

Name _____

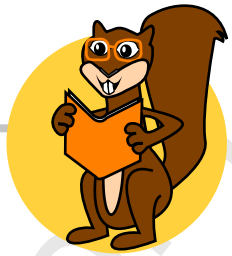

Addition

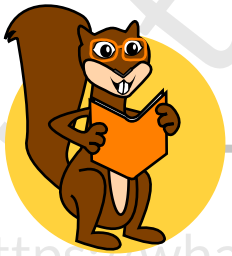

Add each number and write the answer

https://whatistheurl.com

14 + 16 =	16 + 9 =	15 + 17 =	15 + 11 =
12 + 7 =	11 + 11 =	18 + 9 =	14 + 2 =
13 + 7 =	16 + 2 =	13 + 1 =	19 + 15 =
20 + 18 =	18 + 5 =	10 + 10 =	17 + 15 =

https://whatistheurl.com

Name _____

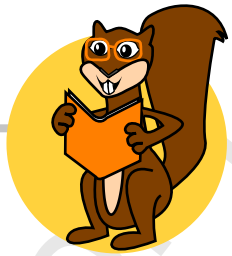

Addition

Add each number and write the answer

https://whatistheurl.com

20 + 3 =	14 + 17 =	14 + 2 =	19 + 13 =
10 + 20 =	15 + 5 =	12 + 12 =	18 + 4 =
17 + 20 =	11 + 16 =	19 + 8 =	20 + 6 =
11 + 19 =	18 + 19 =	13 + 10 =	20 + 7 =

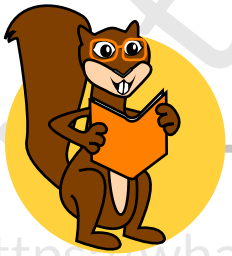

https://whatistheurl.com

Name _____

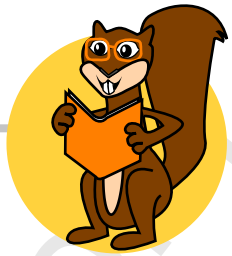

Addition

Add each number and write the answer

https://whatistheurl.com

18 + 1	15 + 18	16 + 17	10 + 5
14 + 4	10 + 13	17 + 16	19 + 3
12 + 6	11 + 10	15 + 20	12 + 9
14 + 14	19 + 12	14 + 13	17 + 17

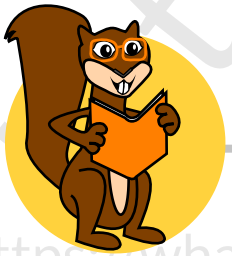

https://whatistheurl.com

Name _____

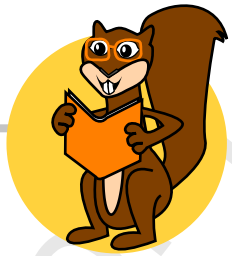

Addition

Add each number and write the answer

https://whatistheurl.com

12 + 15	18 + 5	19 + 6	17 + 18
16 + 2	10 + 5	19 + 19	11 + 14
10 + 7	11 + 3	14 + 9	13 + 4
15 + 9	12 + 1	20 + 14	13 + 10

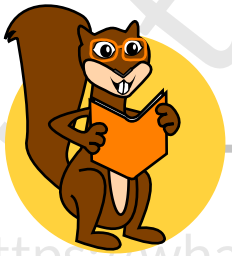

https://whatistheurl.com

Name _____

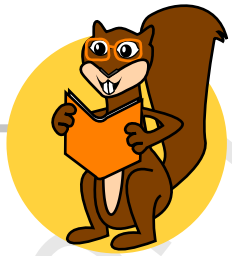

Addition

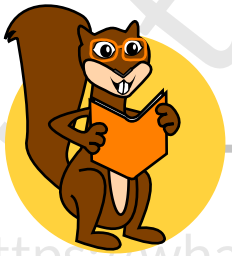

Add each number and write the answer

https://whatistheurl.com

18 + 9 =	13 + 12 =	18 + 7 =	12 + 8 =
18 + 14 =	12 + 17 =	16 + 12 =	20 + 5 =
17 + 4 =	16 + 3 =	13 + 16 =	16 + 19 =
11 + 20 =	15 + 18 =	19 + 4 =	19 + 2 =

https://whatistheurl.com

Name _____

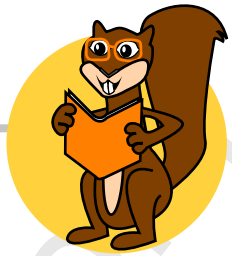

Addition

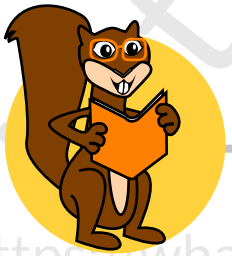

Add each number and write the answer

https://whatistheurl.com

13 + 4 =	11 + 17 =	15 + 9 =	10 + 19 =
13 + 4 =	15 + 18 =	12 + 20 =	11 + 10 =
18 + 10 =	19 + 11 =	18 + 9 =	16 + 7 =
17 + 19 =	20 + 7 =	12 + 17 =	10 + 6 =

https://whatistheurl.com

Name _____

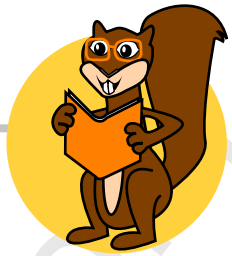

Addition

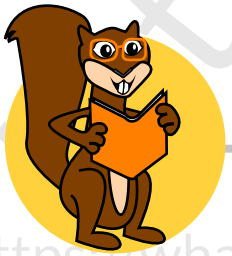

Add each number and write the answer

https://whatistheurl.com

16 + 6 =	11 + 9 =	13 + 8 =	12 + 15 =
14 + 1 =	19 + 20 =	20 + 10 =	11 + 9 =
20 + 5 =	12 + 3 =	13 + 14 =	15 + 4 =
16 + 7 =	17 + 5 =	15 + 18 =	17 + 3 =

https://whatistheurl.com

Name _____

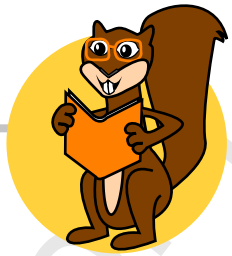

Addition

Add each number and write the answer

https://whatistheurl.com

12 + 16	13 + 14	14 + 18	18 + 4
20 + 7	13 + 17	19 + 11	10 + 12
18 + 16	17 + 17	17 + 20	16 + 13
11 + 1	10 + 6	20 + 5	10 + 9

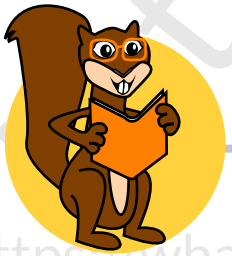

https://whatistheurl.com

Name _____

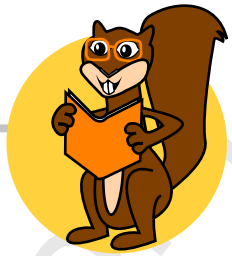

Addition

Add each number and write the answer

https://whatistheurl.com

10 + 10 =	10 + 15 =	19 + 7 =	19 + 8 =
11 + 9 =	14 + 19 =	18 + 18 =	12 + 12 =
15 + 17 =	18 + 20 =	12 + 7 =	20 + 14 =
17 + 16 =	13 + 4 =	13 + 11 =	14 + 2 =

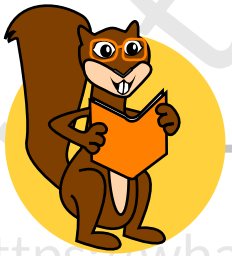

https://whatistheurl.com